On-Screen Test Instructions (shown at the beginning of the test)

The test is in two parts: **Part A** (Non-Voice Sections) & **Part B** (Voice Section).
Both parts are compulsory. Kindly follow the instructions given below.

Instructions:

Step 1: To begin the test - Click on **Part A**. Don't click on **Part B** or **NAC Report** before you attempt **Part A**. (Screen 1)

Step 2: Enter your **NAC Registration ID** and other information as requested of you for authentication. (Screen 2)

Step 3: After authentication, you will be directed to the Test Home Page. Make a note of the **TIN (Test Identification Number)**, which is provided on the Test Home Page. The **TIN** is required for you to attempt **Part B**. (Screen 3 and Screen 4)

Step 4: After completing **Part A,** click on **Part B**. (Screen 5)

Step 5: Enter **TIN** to initiate **Part B**. (Screen 6)

Step 6: After completing **Part B**, click on '**Menu**' and select '**Exit**' to close **Part B** (Screen 7).

Step 7: After completing **Part B**, click on the **NAC Report** (Screen 8) and enter your **NAC Registration ID** to view your score & print your NAC Score Card. (Screen 9)

Answers for the following sections (from Part-A) are shown on Page15:

- *Section-1: English Writing*
- *Section-2: Analytical Ability*
- *Section-3: Quantitative Ability*

PART-A

Section-1: English Writing

No. of Questions: 20 **Duration: 20 mins**

Instruction: Read the following passage and answer the question(s) that follow(s).

Passage:

Dr Brigid van Wanrooy of the Workplace Research Center at the University of NSW has just released the second Report of a five-year study of 8,000 Australian workers. One of the issues highlighted in the second Report concerns working hours and workload. The research finds that full-time employees work an average of 44 hours per week. More than 29 per cent of the group studied would like to reduce their hours.

The study also found that men tended to work longer full-time hours than women, which is probably explained by the fact that many more women work part-time hours than men.

A disturbing finding was that in households with children, where both couples work, the average combined hours worked per week is 81.

Long working hours are not of themselves harmful provided work-life balance needs are met. In fact, self-employed workers averaged 52 hours a week. The advantage of being self-employed is the sense of ownership and control, which may ameliorate the negative impact of longer hours.

Working longer hours to cope with and/or pay off credit card or mortgage debt can be stressful.

1. The report says that long working hours are not in themselves harmful provided

   a) the worker is healthy
   b) the worker is not overburdened with work
   c) the worker is not a housewife but is unmarried
   d) the worker is able to balance his/her life needs with the number of hours worked

2. What is the fraction of the people who want to reduce their working hours?

   a) more than half
   b) a little more than a quarter
   c) all the people
   c) a little less than a quarter

3. Which group of people preferred part-time work?

   a) couples with children
   b) women with children
   c) men with children
   d) none of the above

4. What do self-employed workers who work 52 hours a week feel about their work?

   a) they are happy to work long hours as they are in control
   b) they are happy to make a lot of money
   c) they are happy not to have family responsibilities
   d) they are happy to get paid overtime

Instruction: Rearrange the following sentences in order to form a coherent paragraph and fill in the boxes with the appropriate numbers (1-4):

5. 1) Last Monday, when my mother woke me up later than usual, I sat up with a start. ☐
   2) I had only twenty minutes to get ready to go and catch the college bus. ☐
   3) I jumped out of the bed as if a crab had been sitting underneath me. ☐
   4) I rubbed my eyes and looked at the clock, it showed 7.10 a.m. ☐

Instruction: Select the option that best completes the sentence below:

6. The (flaver/flavour) of the month seems to be strawberry.

   a) flaver
   b) flavour

Instruction: Select the option that best completes the sentence below:

7. The (circumnavigation/circanavigation) of the earth around the sun takes twenty-four hours.

   a) circumnavigation
   b) circanavigation

Instruction: Select the correct preposition from the list to fill in the blank(s).

8. The latest fashion is to wear your scarf _____ your shirt and no knot is made.

   a) above
   b) of
   c) over
   d) off

Instruction: Select the correct article from the list to fill in the blank(s).

9. Mardi Gras is celebrated on a very large-scale in Rio De Janeiro, _____ former capital of Brazil.

   a) a
   b) the
   c) an
   d) no article

Instruction: Select the correct sentence from the list given below:

10. Pick out the correct sentence from the list of 4 sentences given.

    a) Please forgive the delay to respond to your letter on 19 December 2005. My secretary have been in vacation and I've fell behind with my correspondence.
    b) Please forgive the delay to respond to your letter dated 19 December 2005. My secretary was on vacation and I've fallen behind with my correspondence.
    c) Please forgive the delay to respond to your letter on 19 December 2005. My Secretary had been in vacation and I've felled behind with my correspondence.
    d) Please forgive the delay to respond to your letter on 19 December 2005. My Secretary have been in vacation and I've fallen behind with my correspondence.

Instruction: Select the correct sentence from the list given below:

11. Pick out the correct sentence from the list of 4 sentences given.

a) Having gone to the market I realised that I forgot my purse.
b) After reaching the market, I realised that I had forgotten my purse.
c) Reaching the market afterwards I realise that I forget my purse.
d) I forgot my purse when I reached the market.

Instruction: Select the appropriate synonym for the word highlighted.

12. There was a **deadlock** in the bonus negotiations of the company.

a) no progress
b) people are dead
c) good progress

Instruction: Select the appropriate antonym for the word highlighted.

13. The **provincial** government has laid out its own rules.

a) affluent
b) local
c) sophisticated
d) contentious

Instruction: Select the option closest in meaning to the word highlighted.

14. Students enjoy the convenience of home learning as they take regular programmes or **enrichment** classes.

a) to get rich
b) endeavour
c) to enhance
d) to progress

Instruction: Select the option closest in meaning to the word highlighted.

15. Acme Industries is one of the **leading** manufacturers of machine tools.

a) foremost
b) exciting
c) wonderful
d) infamous

Instruction: Spot the error in the following sentence. Certain parts of the sentence have been underlined as A, B and C. If there is no error, mark it as D. Identify the error.

16. They <u>have to face</u> <u>much troubles</u> on their way to <u>West Bengal</u>.
A **B** **C**

a) A
b) B
c) C
d) D

Instruction: Select the sentence with the correct punctuation.

17. Select the sentence with the correct punctuation.

a) Regular learning is crucial when you want to improve your English skills.
b) When you want to improve your English skills it is crucial for regular learning.

Instruction: Select the sentence with the correct punctuation.

18. Select the sentence with the correct punctuation.

a) Pocket watches generally have an attached chain to allow them to be secured to a waistcoat, lapel, or belt loop, and to prevent them from being dropped.
b) Pocket watches generally have an attached chain to allowed them to be secured to a waistcoat, lapel, or belt loop, and to prevent them from being dropped.

Instruction: Select the correct sentence from the following:

19. Select the sentence with the correct punctuation.

a) "You have bought a dress."
b) "you have bought a dress."

Instruction: Select the correct sentence from the following:

20. Select the sentence with the correct punctuation.

a) Her husband said, "She can cook delicious meals, as well as keep a clean house"
b) Her husband said, "She can cook delicious meals as well as keep a clean house."

Section-2: Analytical Ability

No. of Questions: 16 **Duration: 20 mins**

Instruction: Select the correct option.

Instruction: Read the following information carefully and answer the questions given below:

- There are five friends.
- They are standing in a row facing south.
- Ramu is to the immediate right of Rakesh.
- Geeta is between Seeta and Madhuri.
- Madhuri is between Ramu and Geeta.

1. Who is in the middle?

a) Rakesh
b) Ramu
c) Madhuri
d) none

2. Who is at the extreme left?

a) Rakesh
b) Seeta
c) Madhuri
d) none

3. Who is to the right of Ramu?

a) Madhuri
b) Rakesh
c) Geeta
d) none

4. Who is second to the left from Geeta?

a) Rakesh
b) Seeta
c) Ramu
d) none

5. 'Q' is the brother of 'R', 'P' is the son of 'Q', 'T' is the brother of 'S' and 'S' is the daughter of 'R'. Who are the cousins of 'P'?

a) 'R' and 'Q'
b) 'R' and 'T'
c) 'S' and 'T'
d) 'S' and 'Q'

Instruction: Select the correct option.

6. If ‘A’ is to the south of ‘B’ and ‘C’ is to the east of ‘B’, in what direction is ‘A’ with respect to ‘C’?

a) NE
b) NW
c) SE
d) SW

Instruction: Select the correct option.

7. If 'APTITUDE' is coded as '3N22G22S6C', then 'WINNER' is coded as _____

a) 25G16L7P
b) 25H15L7P
c) 25H16L7P
d) none

Instruction: Select the correct option.

8.

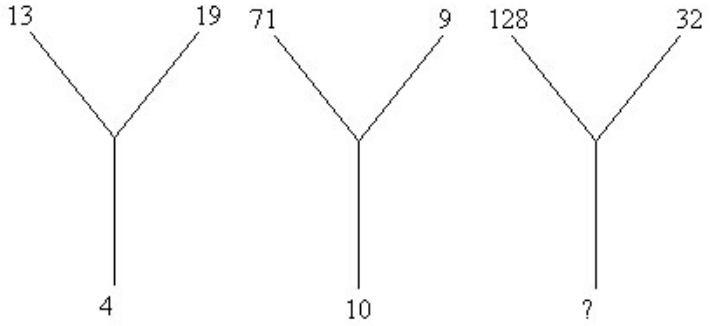

Find the missing number in the following sequence?

a) 10
b) 15
c) 20
d) 25

Instruction: In the following questions, there are three figures which follow a certain sequence or pattern. Find the next figure in the sequence from the answer choices provided below:

9.

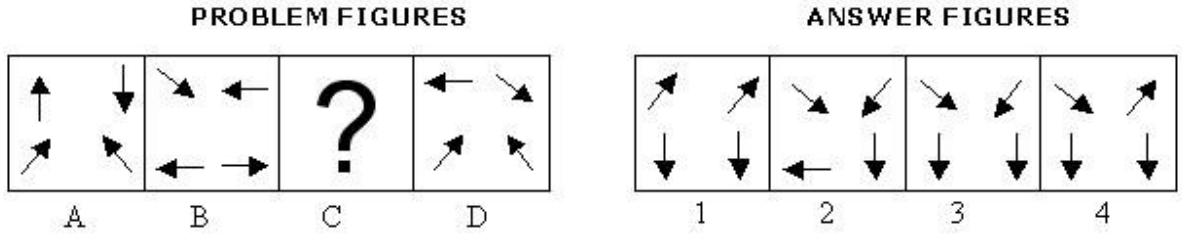

a) 1
b) 2
c) 3
d) 4

Instruction: In the following questions, there are three figures which follow a certain sequence or pattern. Find the next figure in the sequence from the answer choices provided below:

10.

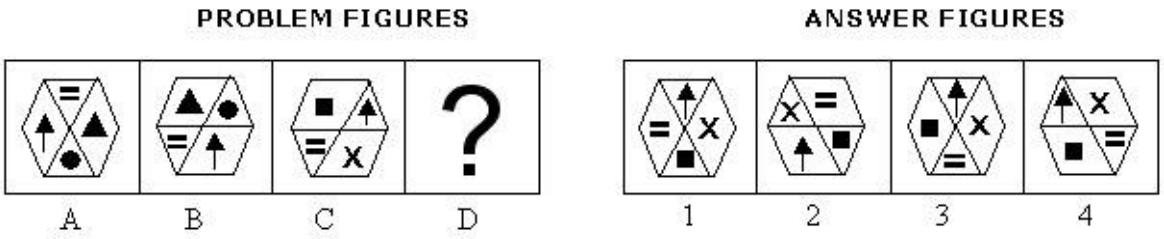

a) 1
b) 2
c) 3
d) 4

Instruction: Select the correct option.

11. Venkat walks 10 kms towards the west and turns 45° to the right and walks another 5 kms, turns 135° to the right and walks 5 kms. He then turns 45° to the right again and walks 8 km. In which direction is he walking now?

a) North
b) West
c) East
d) NE

Instruction: Select the correct option.

12. If * stands for /, / stands for -, + stands for * and - stands for +, then which of the following is True?

(A) 36/12*4+50-8 = -106
(B) 12*8/4+50-8 =45.5
(C) 36*4/12+36-8 = 4.7
(D) 8*36/4+50-8 = 300

a) 'A'
b) 'B'
c) 'C'
d) 'D'

Instruction: Select the correct option.

13. The questions below are based on the following sequence of letters
M N M N N M M N M N M M M U U M N M N N M M M N

How many M's are preceded by N and followed by M?

a) 1
b) 2
c) 3
d) 4

Instruction: Select the correct option.

14. Find the number next in the following series:
60, 30, 20, 15, 12, _____

a) 12
b) 10.5
c) 10
d) none

Instruction: Select the correct option.

15.

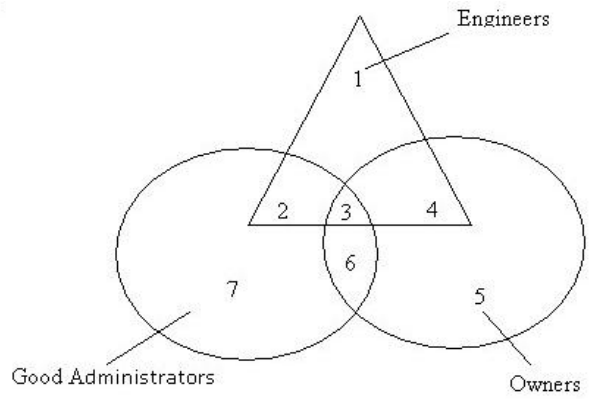

In the given Venn diagram which one represents the Engineers who are not Owners and Good Administrators?

a) 1
b) 2
c) 3
d) 4

Instruction: Select the correct option.

16. How is my father's wife's brother's only sibling's daughter related to me?

a) cousin
b) sister
c) niece
d) aunt

Section-3: Quantitative Ability

No. of Questions: 16 **Duration: 20 mins**

Instruction: Select the correct option.

1. A man can do a job in 25 days. He worked at it for 15 days and then gave up. After that, B completed the work in 10 days. Together, both can finish the job in _____days.

   a) 12 ½days
   b) 25 days
   c) 6 days
   d) 12 days

Instruction: Select the correct option.

2. Four bells ring at intervals of 10 min, 12 min, 15 min, and 20 min, respectively. If they ring together at 8 a.m., find out the interval of time after which they will ring together again.

   a) 9 a.m.
   b) 10 a.m.
   c) 11 a.m.
   d) 1 p.m.

Instruction: Select the correct option.

3. The difference between the simple interest and compound interest obtained on a principal amount at 5% per annum after two years is Rs.35. What is the principal amount?

   a) Rs.15,000
   b) Rs.10,000
   c) Rs.14,000
   d) Rs.13,000

Instruction: Select the correct option.

4. $16\sqrt{?} + \frac{3}{8}$ of 2144 - $\frac{1}{5}$ of 2655 = 30% of 1550

   a) 12
   b) 169
   c) 256
   d) none

Instruction: Select the correct option.

5. The total population of a town of both males and females was 8,000. In one year the male population increased by 10% and the female population by 8%, but the total population increased by 9%. So the number of males in the town is _____

   a) 4,500
   b) 6,000
   c) 5,000
   d) 4,000

Instruction: Select the correct option.

6. An article is sold at Rs.4,000 for a loss of 20%. If it is sold at 20% more, what is profit or loss per cent?

   a) no loss-no gain
   b) 4 % profit
   c) 4% loss
   d) 24% profit

Instruction: Select the correct option.

7. Two numbers are in the ratio 3: 4. The difference between their squares is 28. Find the sum of the squares of these numbers?

   a) 4,096
   b) 390
   c) 420
   d) none

Instruction: Select the correct option.

8. If the numerator of a fraction is increased by 140% and the denominator is increased by 150%, the resultant fraction is 4/15. Find the original fraction?

   a) 3/5
   b) 5/16
   c) 3/10,
   d) none

Instruction: Select the correct option.

9. In an examination, a candidate got 30% marks and failed by 30 marks. If the passing marks are 60% of the total marks, then the maximum marks will be _____

   a) 450
   b) 600
   c) 300
   d) 100

Instruction: Select the correct option.

10. A student reached his school late by half-an-hour after travelling at the speed of 12 mph. By increasing his speed by 3 mph, he reached his school in time the next day. Find out the distance between his house and school?

    a) 15 miles
    b) 30 miles
    c) 45 miles
    d) 60 miles

Instruction: Select the correct option.

11. A diamond falls and breaks into three pieces whose weights are in the ratio 3:4:5. The value of the diamond is proportionate to the square of its weight. If the value of the original diamond is Rs.72, 000, what is the loss in value due to the breakage?

a) Rs.25,000
b) Rs.35,000
c) Rs.45,000
d) Rs.47,000

Instruction: Select the correct option.

12. $\frac{1}{7} \times \frac{21}{5} \div 18 \times 25 = ?$

a) 6/5
b) 54/125
c) 54/25
d) none

Instruction: Select the correct option.

13. A reduction of 20% in the price of sugar enables a housewife to purchase 6 kgs more of it for Rs.240. What is the original price per kg of sugar?

a) Rs.10
b) Rs.8
c) Rs.6
d) Rs.5

Instruction: Select the correct option.

14. If 10 men can reap a field in 4 days, 8 men will reap the same field in --- days.

a) 3.2 days
b) 4 days
c) 5 days
d) 20 days

Instruction: Select the correct option.

15. Travelling at ¾ th of his usual speed a man gets late by 10 minutes. What time does he take travelling at his usual speed?

a) 15 min
b) 20 min
c) 25 min
d) 30 min

Instruction: Select the correct option.

16. A certain number of men can finish a work in 60 days. However, if there were 10 men less, it would take 20 more days for the work to be finished in. How many men were there initially?

a) 10
b) 20
c) 30
d) 40

Section-4: Keyboard Skills

No. of Questions: 2 **Duration: 5 mins**

Instruction: Type the phone numbers in the Table-B boxes (as shown in Table-A). Incorrect keyed-in characters will be deleted by the system automatically & each such character will be counted as an error.

Q1.

Table-A

Place	Phone No.
Alaska	1-097-907-22554
Algeria	213-2-554771
Argentina	54-51-56771
Australia	61-89-874638
Bahrain	973-225541
Belgium	32-50-9640381
Bosnia	387-71-34412
Brazil	55-61-911432
Canada	1-416-746159
Chile	56-2-381697

Table-B

Place	Phone No.
Alaska	
Algeria	
Argentina	
Australia	
Bahrain	
Belgium	
Bosnia	
Brazil	
Canada	
Chile	

Q2.

Instruction: Type the passage in the text area provided. Click on the 'Start' button and type the passage and, on completion, press the 'End' button. Only then will your typing speed be captured by the application. You need to type the passage only once. If you press the 'End' button, then you are not permitted to type the passage again. Incorrect keyed-in characters will be deleted by the system automatically & each such character will be counted as an error.

Passage: The advent of the Internet has revolutionised the way the financial services industry conducts business, empowering organisations with new business models and new ways to offer 24x7 accessibility to their customers. The ability to offer financial transactions online has also created new players in the financial services industry, such as online banks, online brokers and wealth managers who offer personalized services, although such players still account for a tiny percentage of the industry. Over the last few years, the mobile and wireless market has been one of the fastest growing markets in the world and it is still growing at a rapid pace. According to the GSM Association and Ovum, the number of mobile subscribers exceeded 2 billion in September 2005, and now exceeds 2.5 billion (of which more than 2 billion are GSM).

Start End

PART-B

Section-5: Speaking & Listening

No. of Sections: 4 **Duration: 10 mins**

This is an automated spoken language test that is taken on the computer using a headphone & microphone.

Part A: Reading. *Please read the sentences as you are instructed.*

Examples:
1. The driveway to the Patterson house is steep and uneven.
2. They don't mind; they're used to driving up the narrow road in the dark.
3. Often, during the winter months, guests park on the side of the road.
4. That's okay; there's plenty of room on the road and not much traffic.
5. Many people believe that most politicians are not honest.
6. Yet they'll also say that the ones they vote for are the exceptions.
7. It is other people's choices who are not honest.
8. The logical problem with their position seems to escape them.

Part B: Repeat. *Please repeat each sentence that you hear.*

Example: A voice says, “Leave town on the next train.”
and you say, “Leave town on the next train.”

More examples:
1. It is easy to listen to instructions than to follow the book.
2. I was going to see my wife when I met with an accident.
3. The shop is just 15 minutes away from my place.
4. I made a lot of new friends at the party.
5. The doctor was not available at the clinic when I called.

Part C: Questions. *Please just give a simple answer to the questions.*

Example: A voice says, "Would you get water from a bottle or a newspaper?"
and you say, "a bottle" or "from a bottle".

More examples:
1. Would a piece of wood float or sink?
2. The customer had an overwhelming feeling. Was he happy or disappointed?
3. To preserve an ice-cream, would you use a cupboard or a refrigerator?
4. I made a quick recovery from my illness. Should I be glad or sad?
5. I want to go swimming. Should I go to a swimming pool or to a bathroom?

Part D: Sentence Builds. *Please rearrange the word groups into a sentence.*

Example: A voice says, "was reading"... "my mother"... "her favorite magazine"
and you say, "My mother was reading her favorite magazine."

More examples:
1. “but I was”...”my friend called”... “not at home”
2. “to buy fruits”... “is going to the market”... “my father”
3. “at the restaurant”... “the other day”... “I was hoping to see you”
4. “to see a lawyer”... “before attending the class”... “I had to go”
5. “that incident”... “to forget”... “it must not be easy”

Answers:

Section-1: English Writing	Section-2: Analytical Ability	Section-3: Quantitative Ability
1. d) the worker is able to balance his/her life needs with the number of hours worked	1. c) Madhuri	1. a) 12 ½days
2. b) a little more than a quarter	2. a) Rakesh	2. a) 9 a.m.
3. b) women with children	3. a) Madhuri	3. c) Rs.14, 000
4. a) they are happy to work long hours as they are in control	4. c) Ramu	4. d) none
5. 1 - 4 - 3 - 2	5. c) 'S' and 'T'	5. d) 4,000
6. b) flavour	6. d) SW	6. c) 4% loss
7. a) circumnavigation	7. a) 25G16L7P	7. d) none
8. c) over	8. c) 20	8. d) none
9. b) the	9. d) 4	9. d) 100
10. b) Please forgive the delay to respond to your letter dated 19 December 2005. My secretary was on vacation and I've fallen behind with my correspondence.	10. d) 4	10. b) 30 miles
11. b) After reaching the market, I realised that I had forgotten my purse.	11. b) West	11. d) Rs.47,000
12. a) no progress	12. a) 'A'	12. d) none
13. b) local	13. c) 3	13. a) Rs.10
14. c) to enhance	14. c) 10	14. c) 5 days
15. a) foremost	15. b) 2	15. d) 30 min
16. b) B	16. b) sister	16. d) 40
17. a) Regular learning is crucial when you want to improve your English skills.		
18. a) Pocket watches generally have an attached chain to allow them to be secured to a waistcoat, lapel, or belt loop, and to prevent them from being dropped.		
19. a) "You have bought a dress."		
20. b) Her husband said, "She can cook delicious meals as well as keep a clean house."		